ETKİNLİK 1

Onluk taban bloklarıyla toplama işlemleri yapalım.

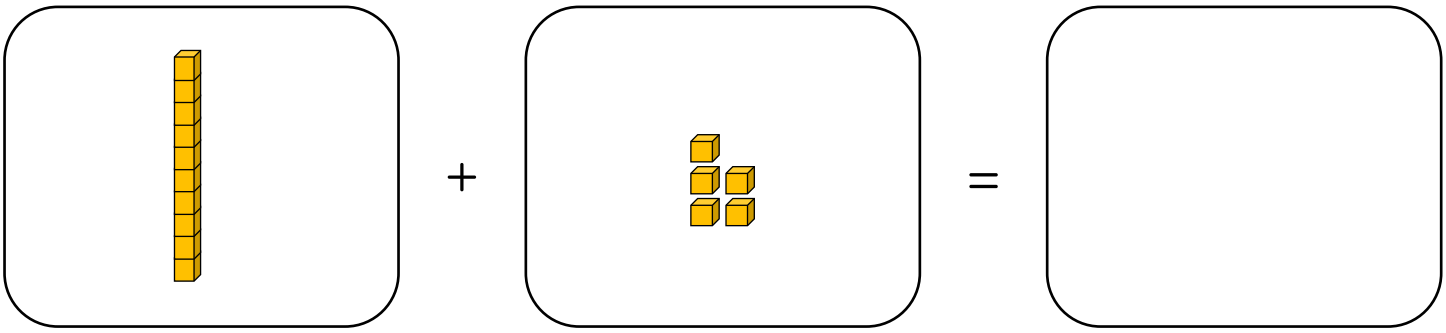

..... + ... = ...

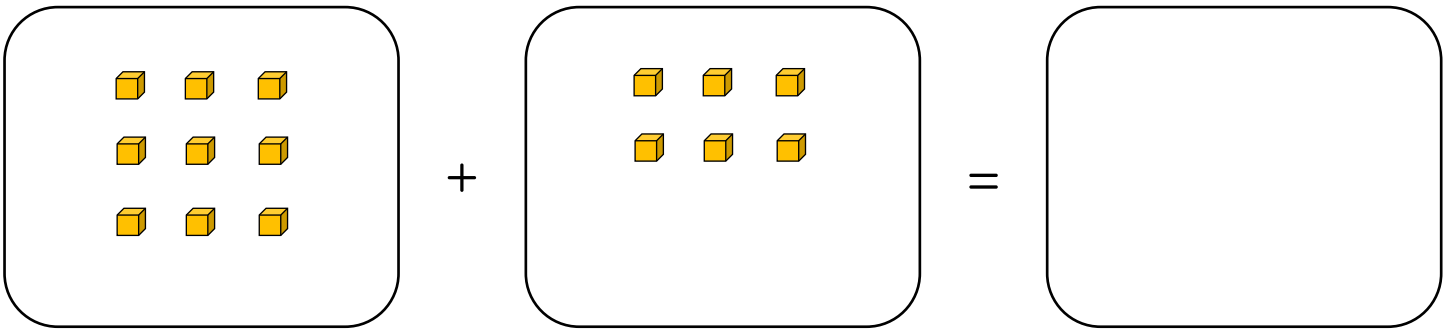

..... + ... = ...

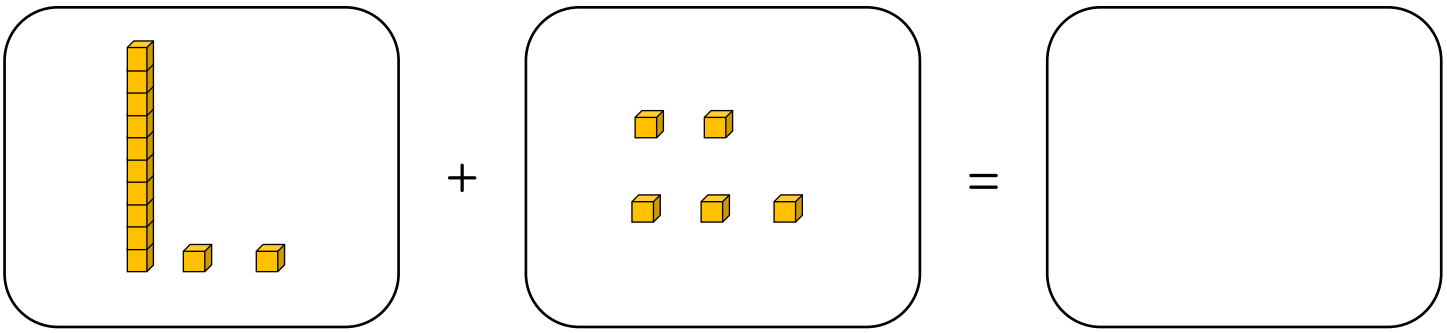

..... + ... = ...

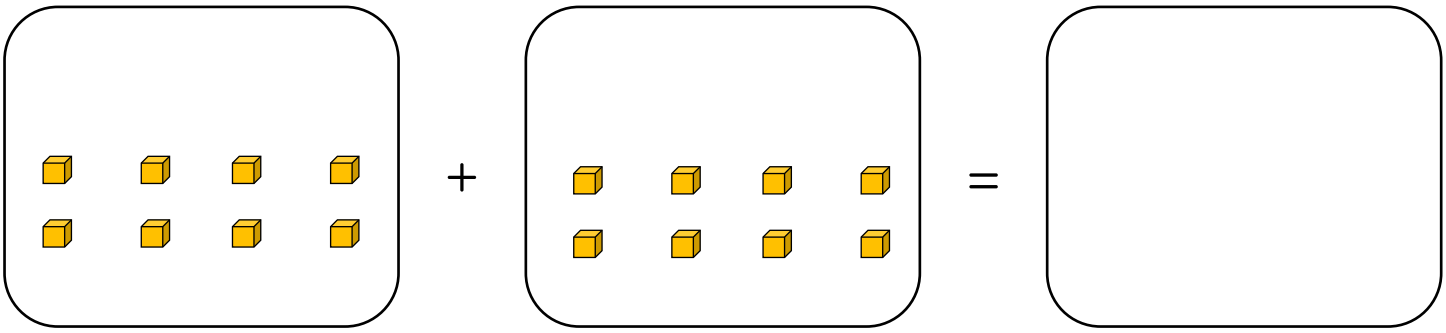

..... + ... = ...

TOPLAMA İŞLEMİ 2

1. SINIF

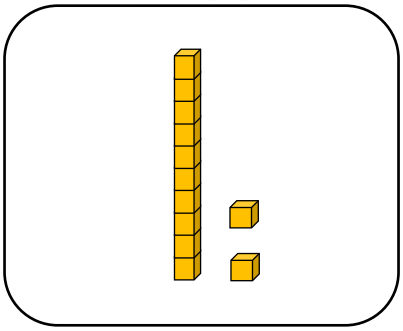

+

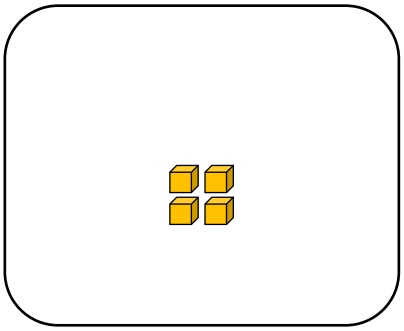

=

..... + ... = ...

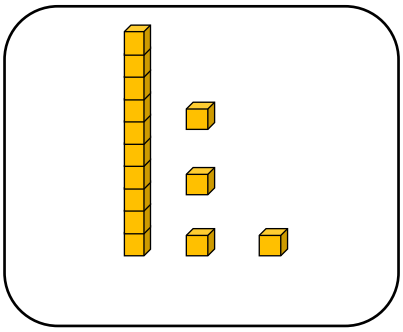

+

=

..... + ... = ...

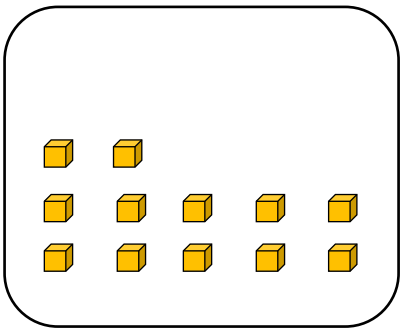

+

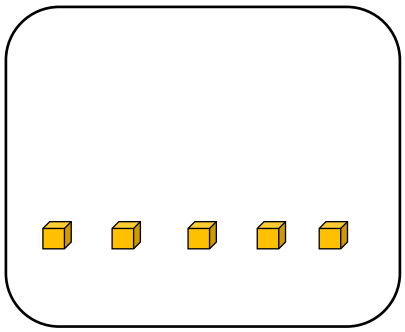

=

..... + ... = ...

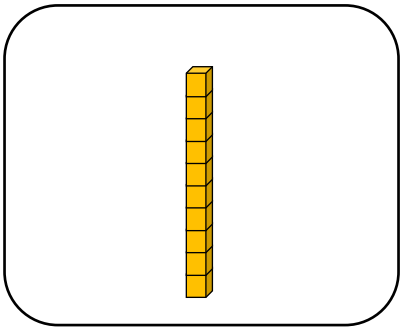

+

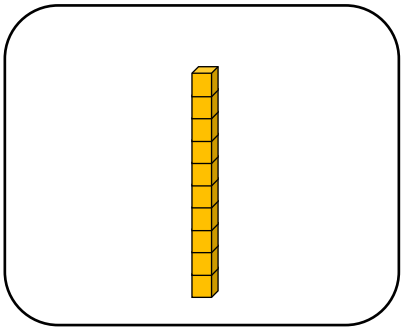

=

..... + ... = ...