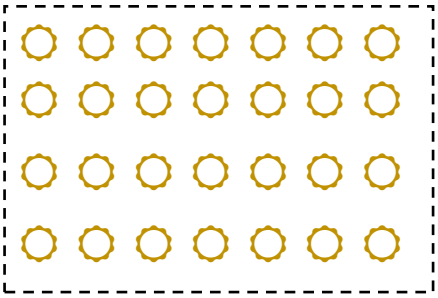

ETKİNLİK 1 Görsellerin sayılarını bulup onluk ve birliklerine ayıralım.

Onluk Birlik

....

.....

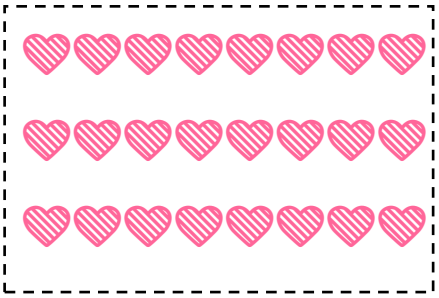

Onluk Birlik

....

.....

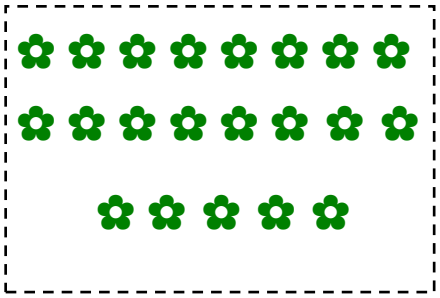

Onluk Birlik

....

.....

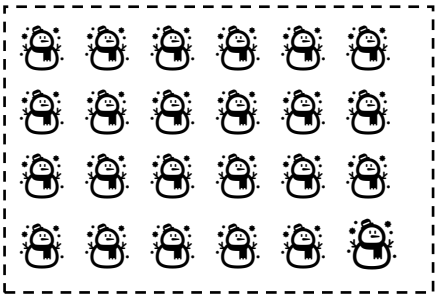

Onluk Birlik

....

.....

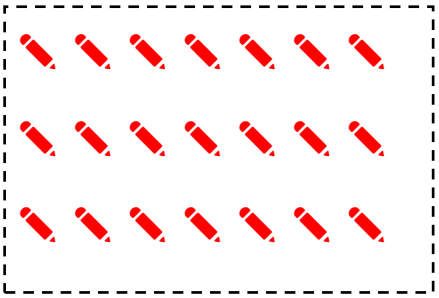

Onluk Birlik

....

.....

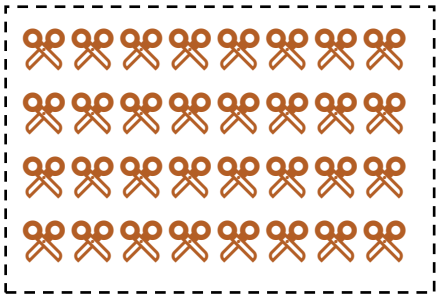

Onluk Birlik

....

.....

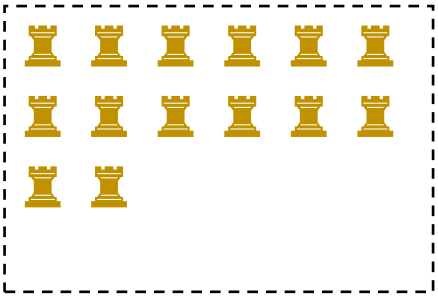

Onluk Birlik

....

.....

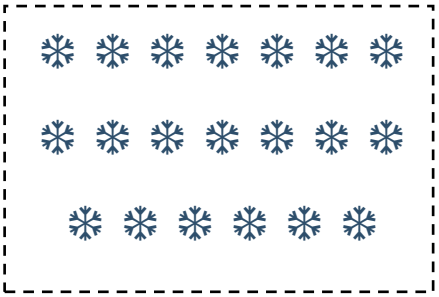

Onluk Birlik

....

.....

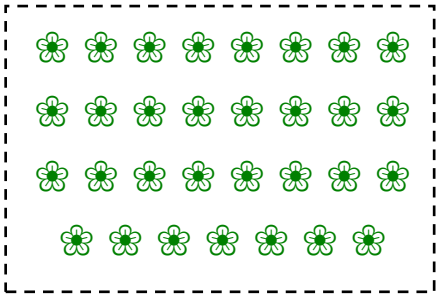

Onluk Birlik

....

.....

ETKİNLİK 2

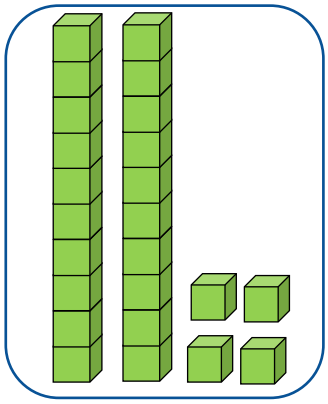

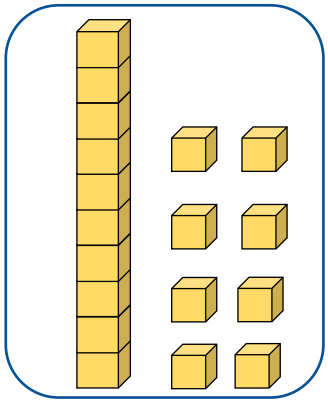

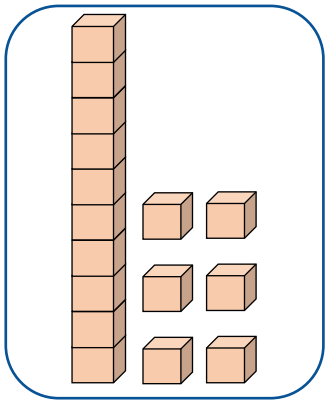

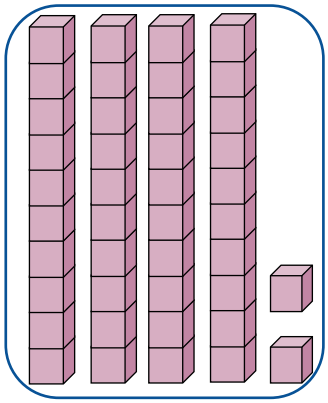

Sayıları onluk taban bloklarıyla eşleştirelim.

50

27

35

21

16

24

42

18

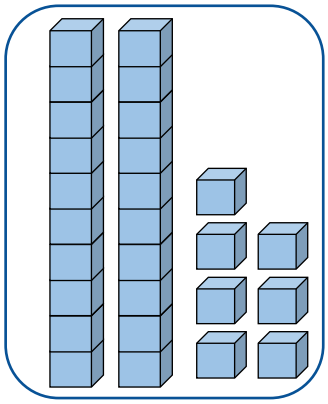

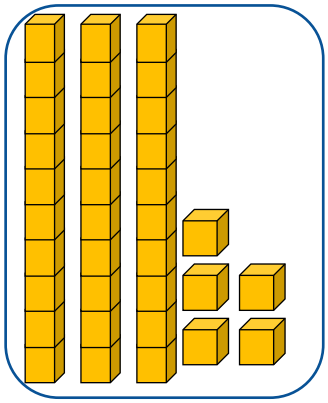

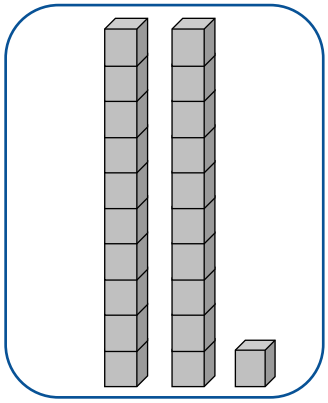

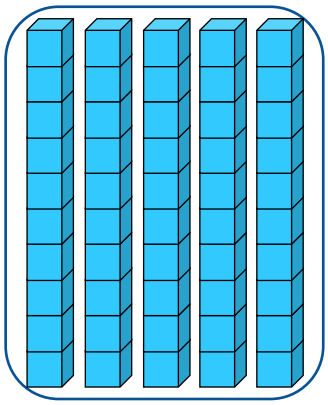